ألون بطاقة الرقم المناسب

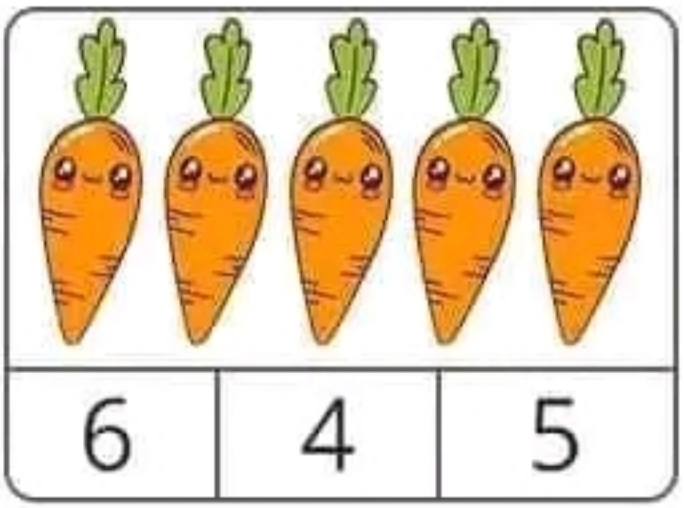

6	4	5

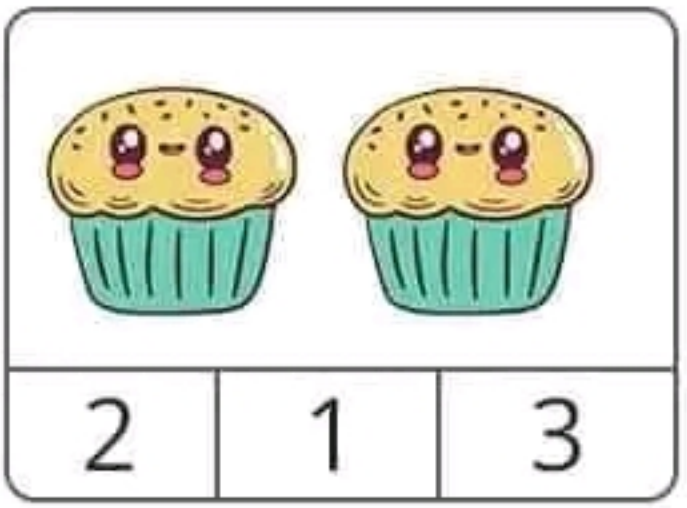

2	1	3

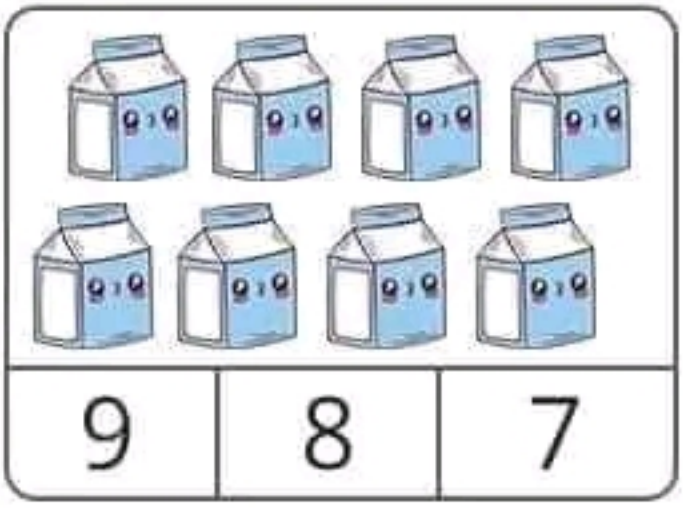

9	8	7

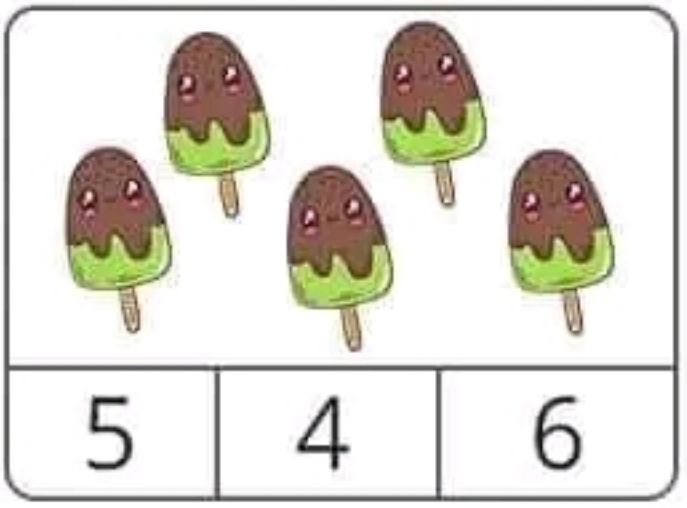

5	4	6

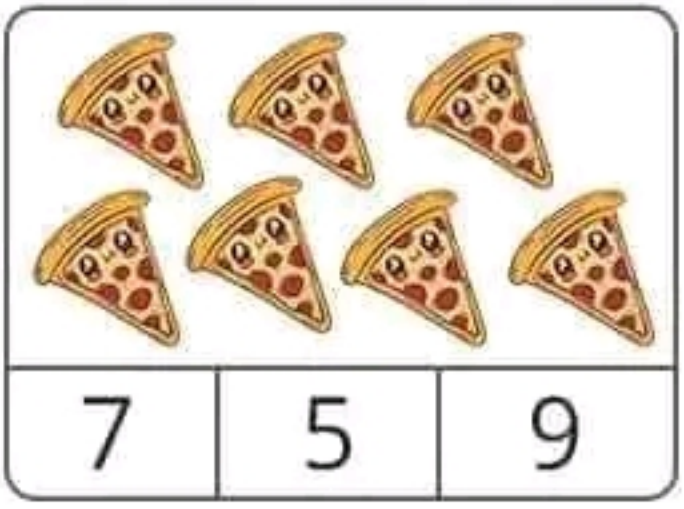

7	5	9

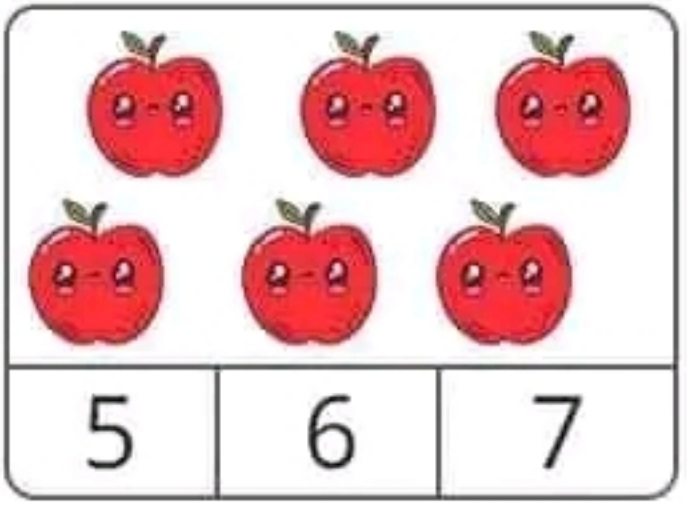

5	6	7

ألون بطاقة الرقم المناسب

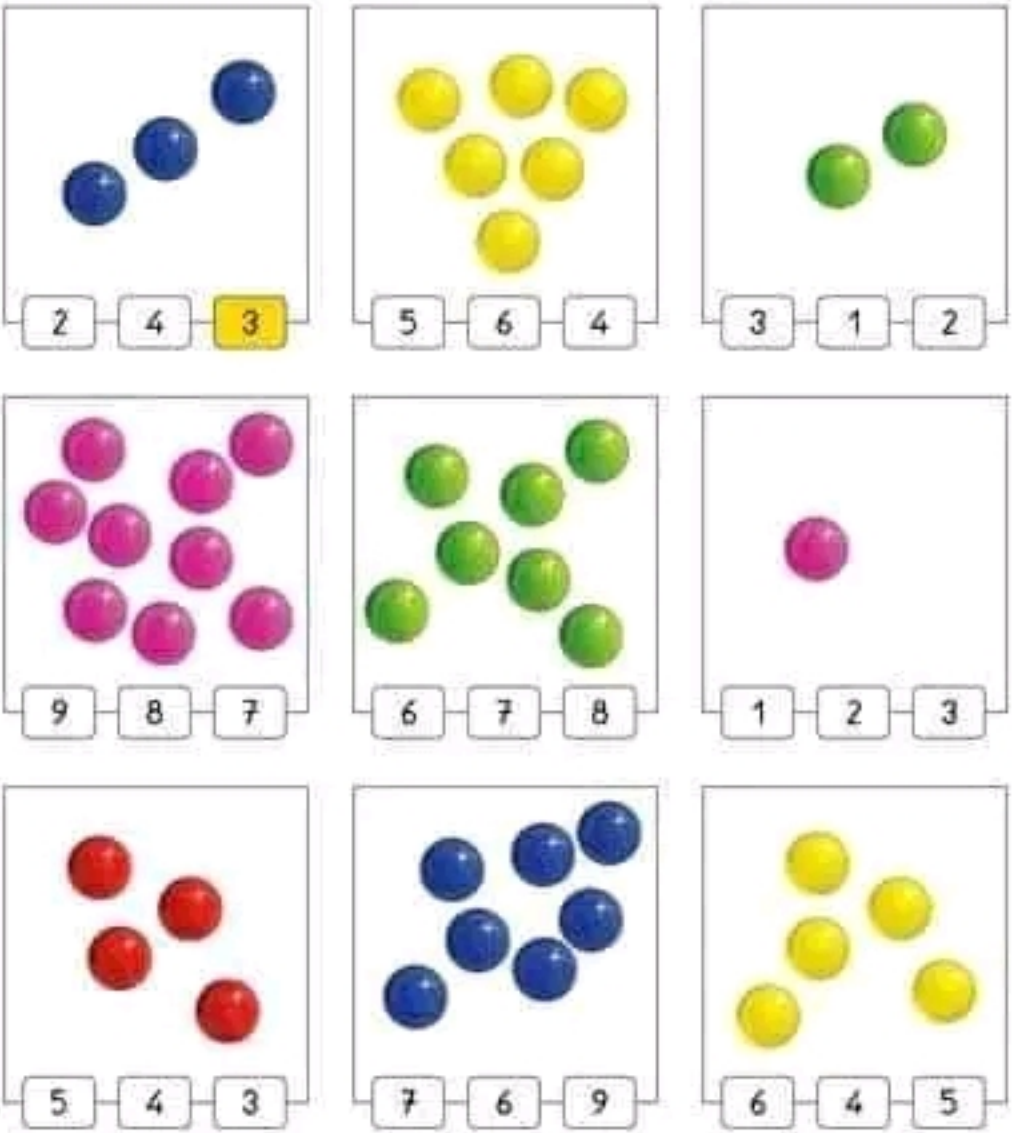

أكتب الرقم المناسب

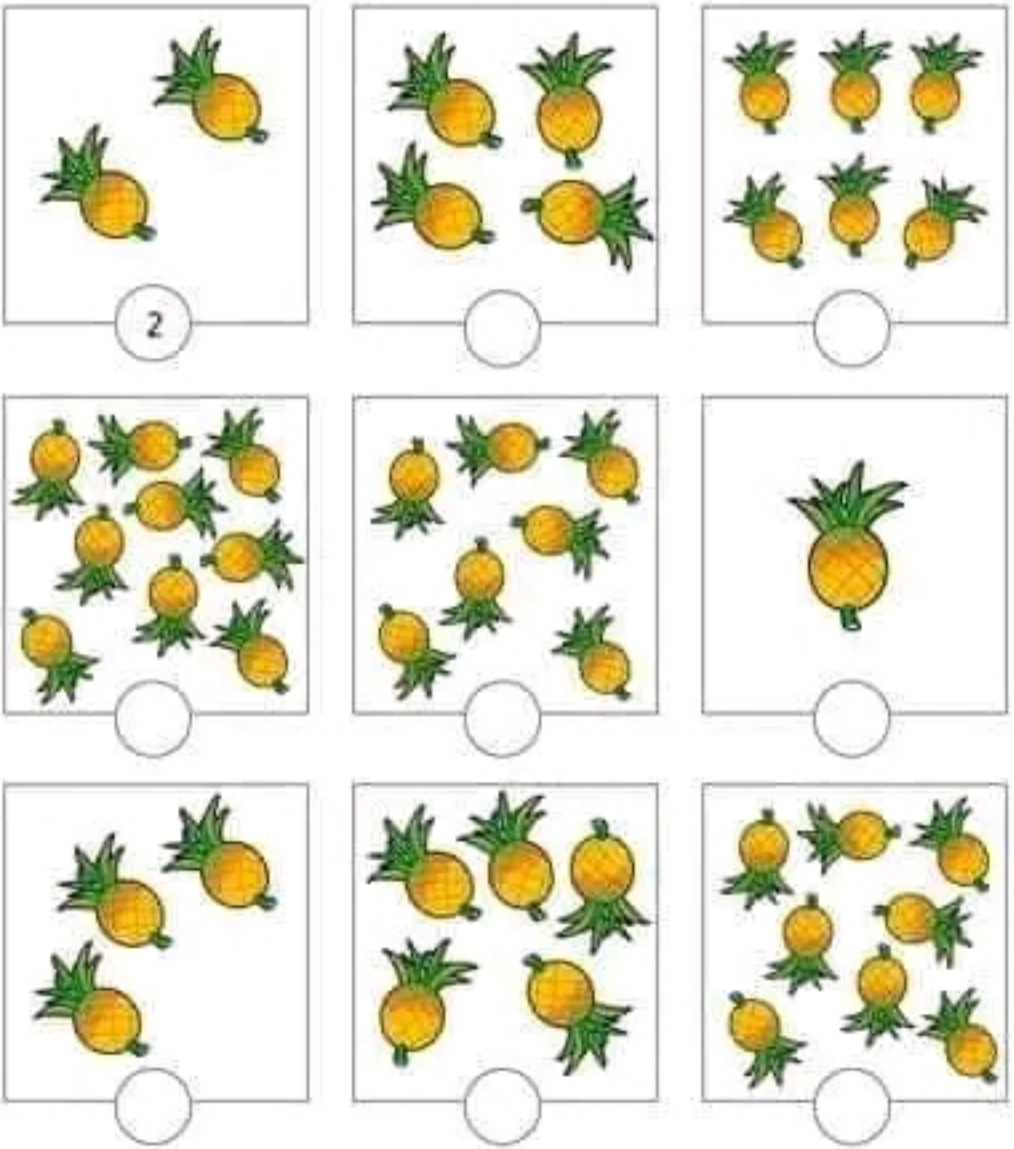

أكمل الربط

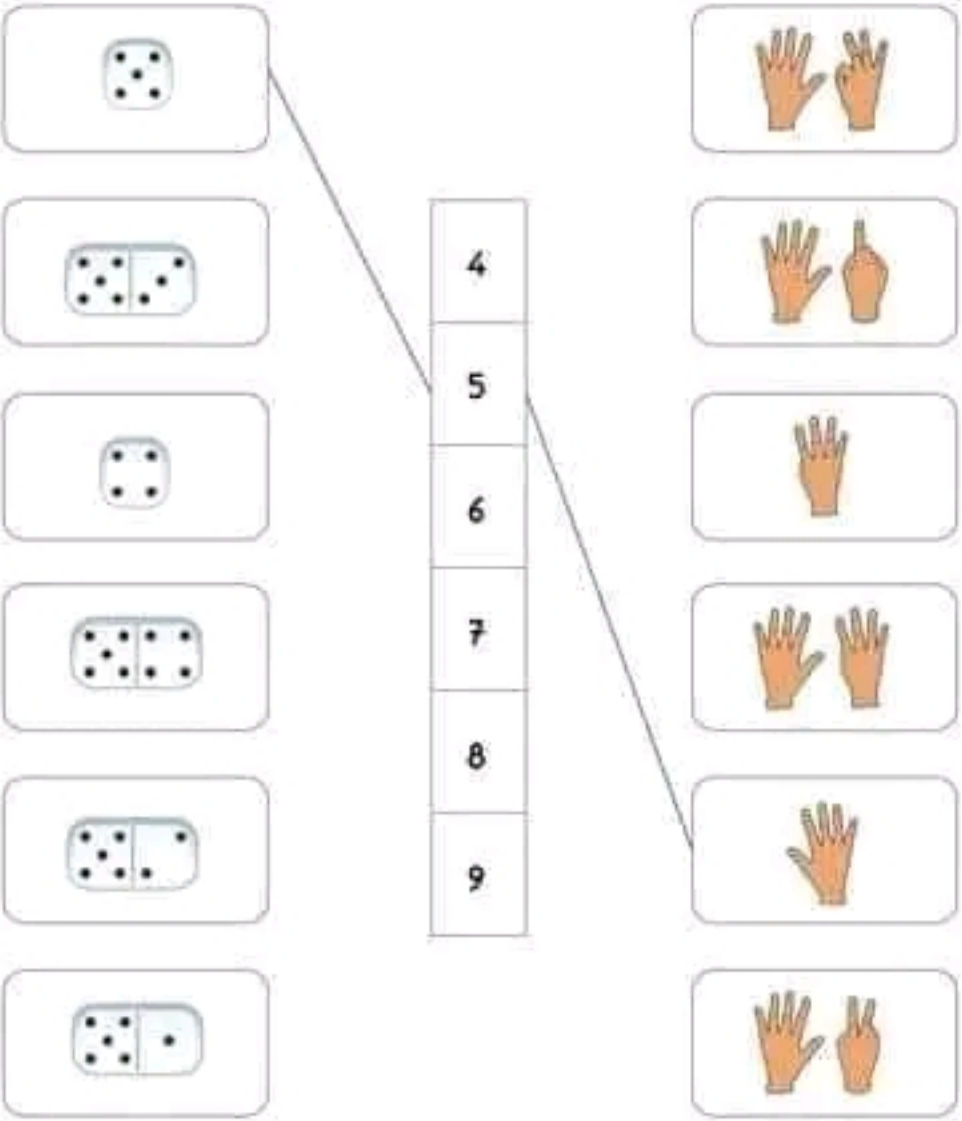

أكمل بالرقم المناسب

1		3	4		6	7	8		10
1	2		4	5		7	8	9	
	2	3		5	6	7		9	10
1		3	4		6	7		9	10

	9	8	7	6		4	3	2	
10	9		7	6	5		3		1
10		8	7		5	4		2	1
10	9	8	7		5		3	2	

3- أكمل كتاب الأعداد على الشّريط العددي

.	2	.	.	5	.	7	.	9	.

4-

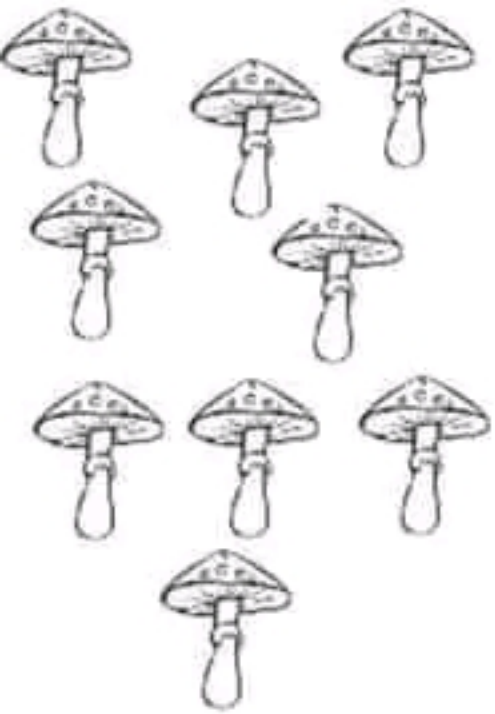

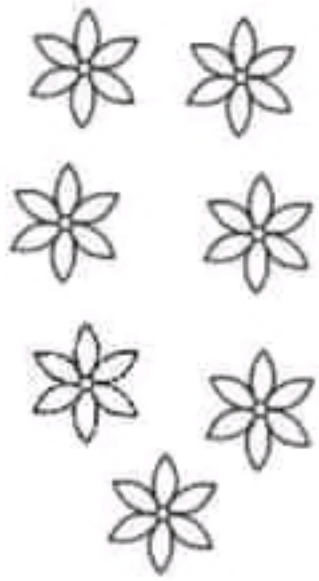

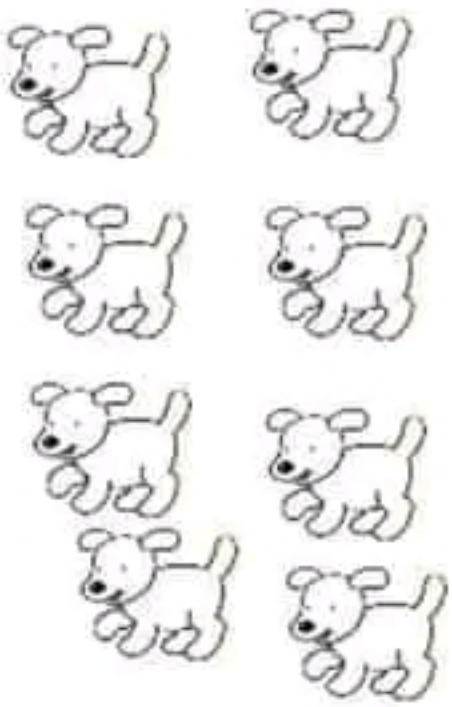

أعدّ و أكتب العدد المناسب في الخانة

.	.	.

5-

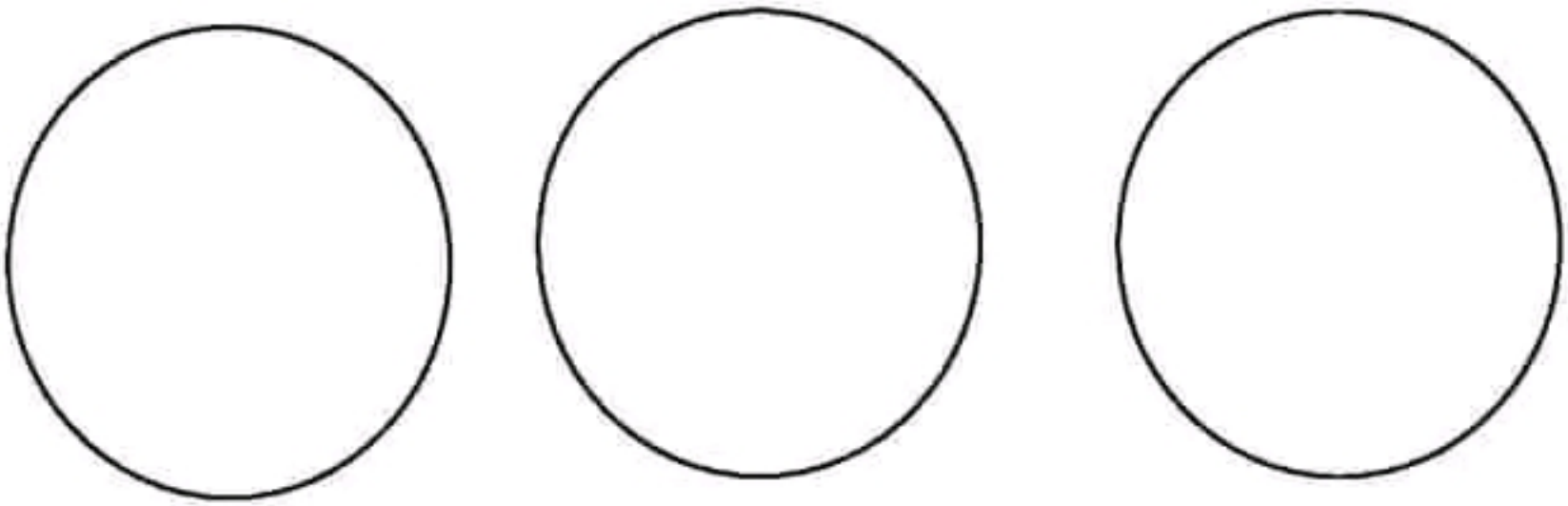

أرسم قريصات داخل كلّ حيز.

6	4	5

انجز العمليات الاتية

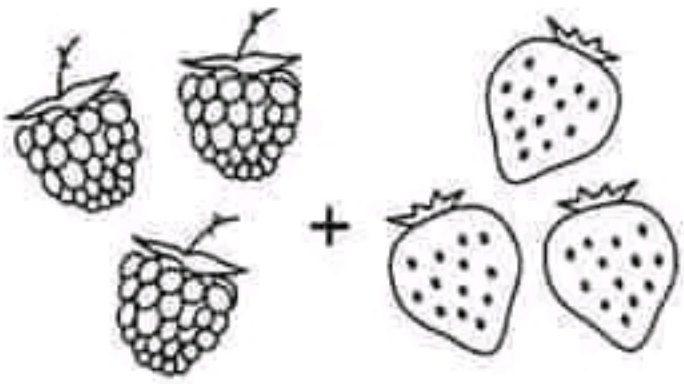

3	+	3	=	

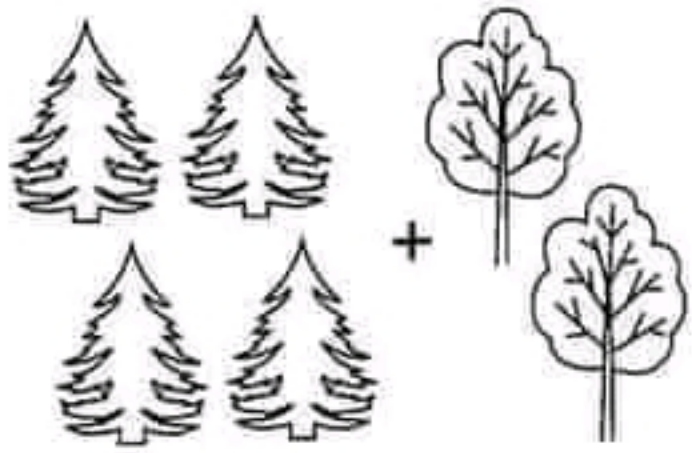

4	+	2	=	

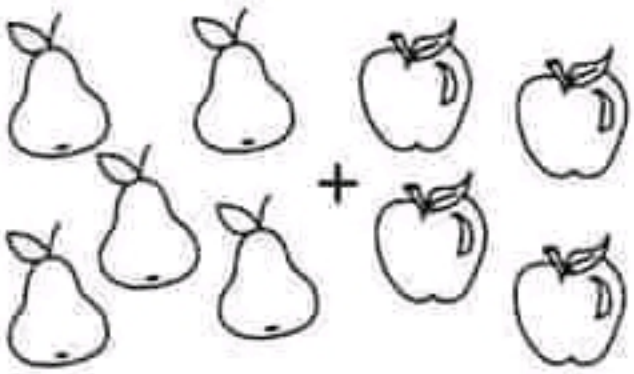

5	+	4	=	

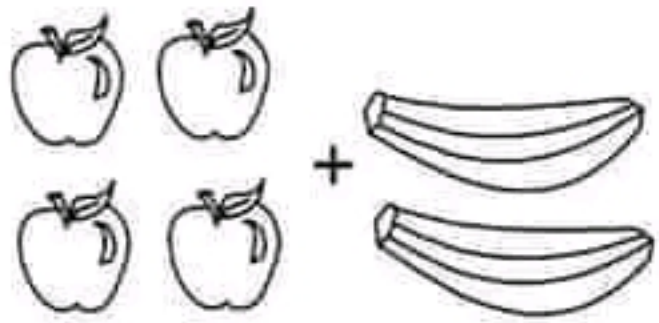

4	+	2	=	

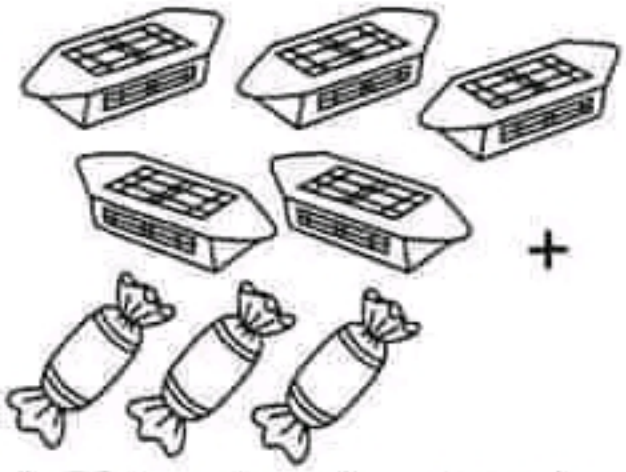

5	+	3	=	

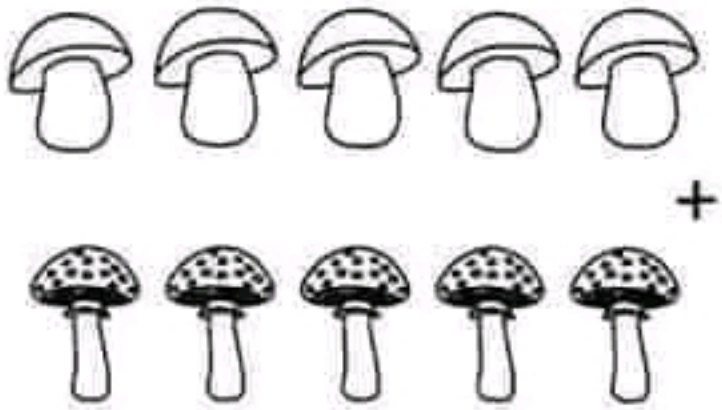

5	+	5	=	